Name _____ Date _____

8.2 Practice

For use after Lesson 8.2

Find the surface area of the prism.

1.

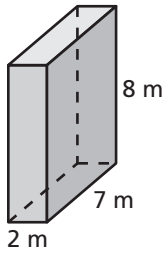

2.

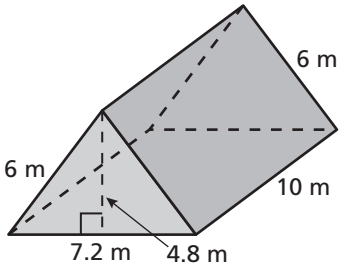

3.

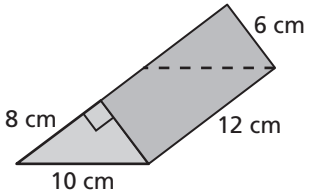

4.

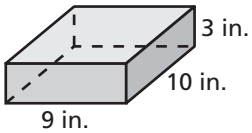

5.

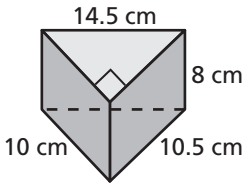

You buy a ring box as a birthday gift that is in the shape of a triangular prism. What is the least amount of wrapping paper needed to wrap the box?

Copyright © Big Ideas Learning, LLC
All rights reserved.